Rakamlar ve Sayılar

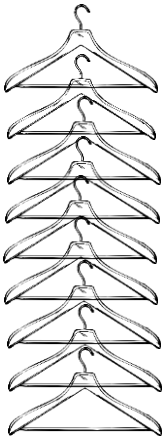

Görselleri inceleyerek nesne sayısını yazalım.

9 9 9

1

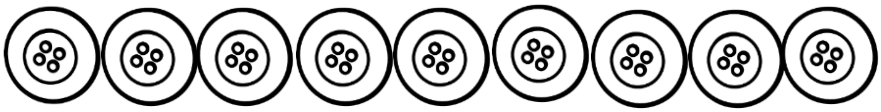

9 9 9 9 9 9 9 9 9 9 9 9 9

9 9 9 9 9 9 9 9

9 9 9 9 9 9

9 9 9

9 9

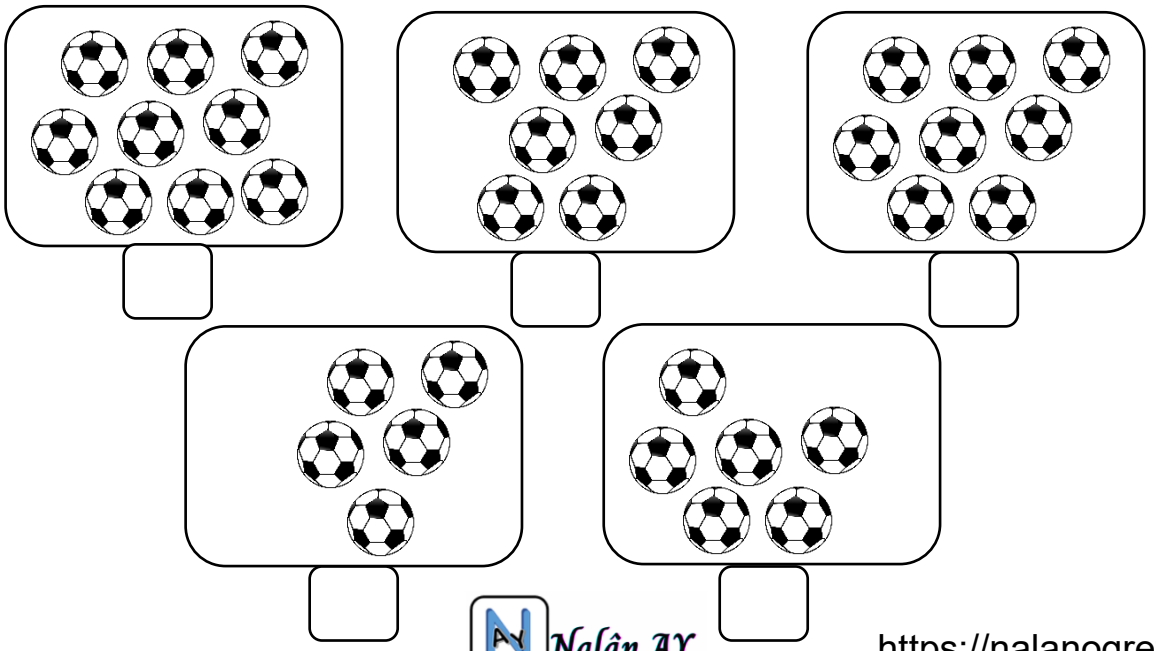

Aşağıdaki şekillerin içindeki topların sayılarını altlarındaki kutucuklara yazınız.