Rakamlar ve Sayılar

Görselleri inceleyerek nesne sayısını yazalım.

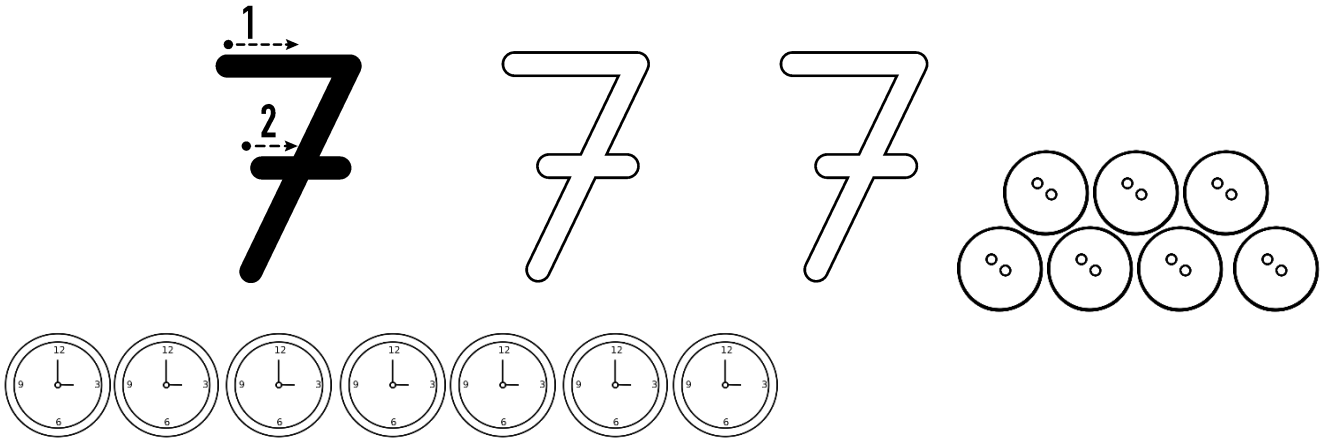

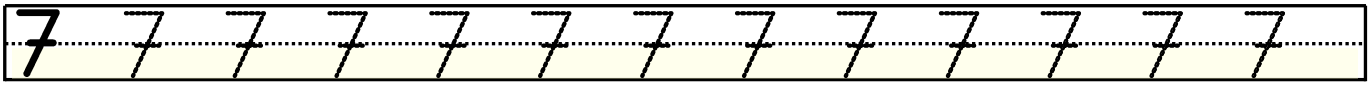

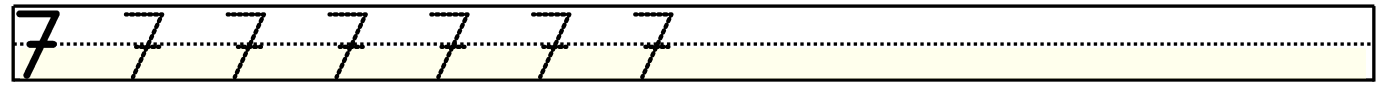

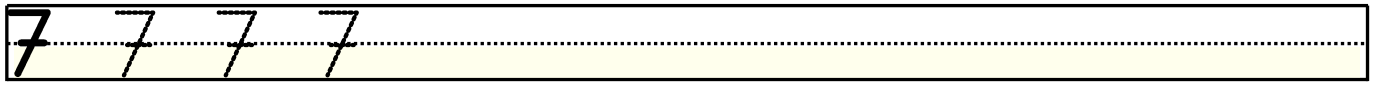

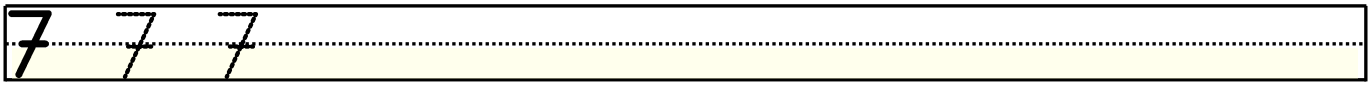

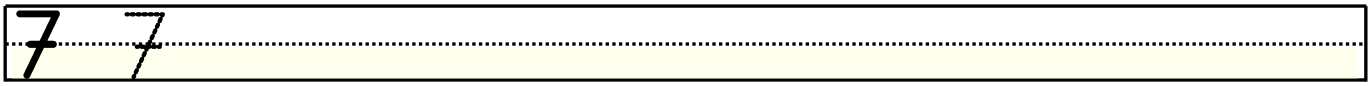

Aşağıdaki şekillerin üzerlerine altlarındaki sayı kadar top çiziniz.

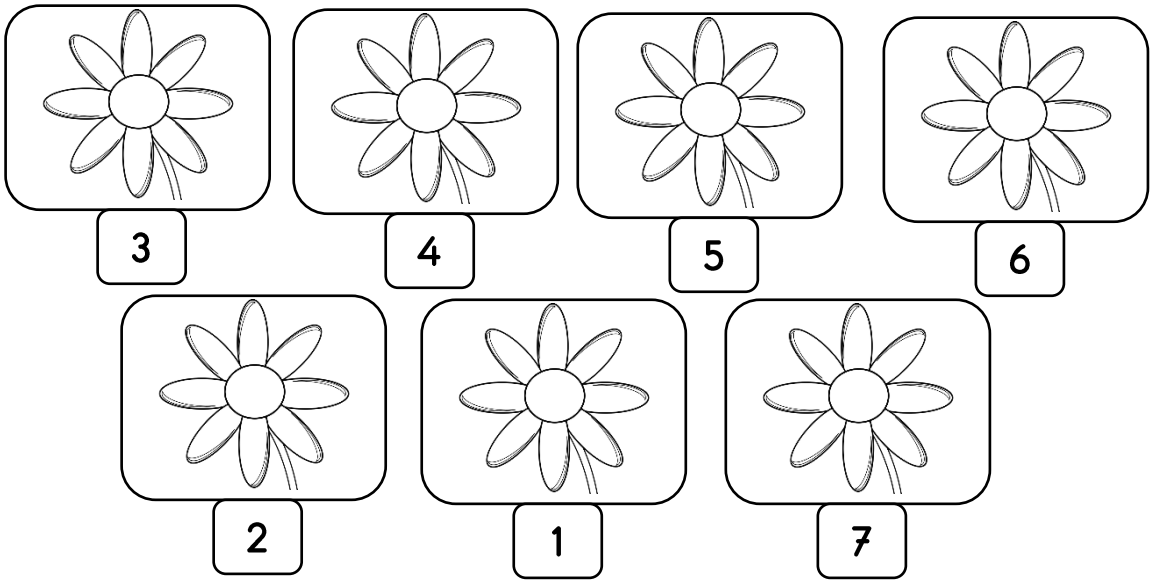