Rakamlar ve Sayılar

Görselleri inceleyerek nesne sayısını yazalım.

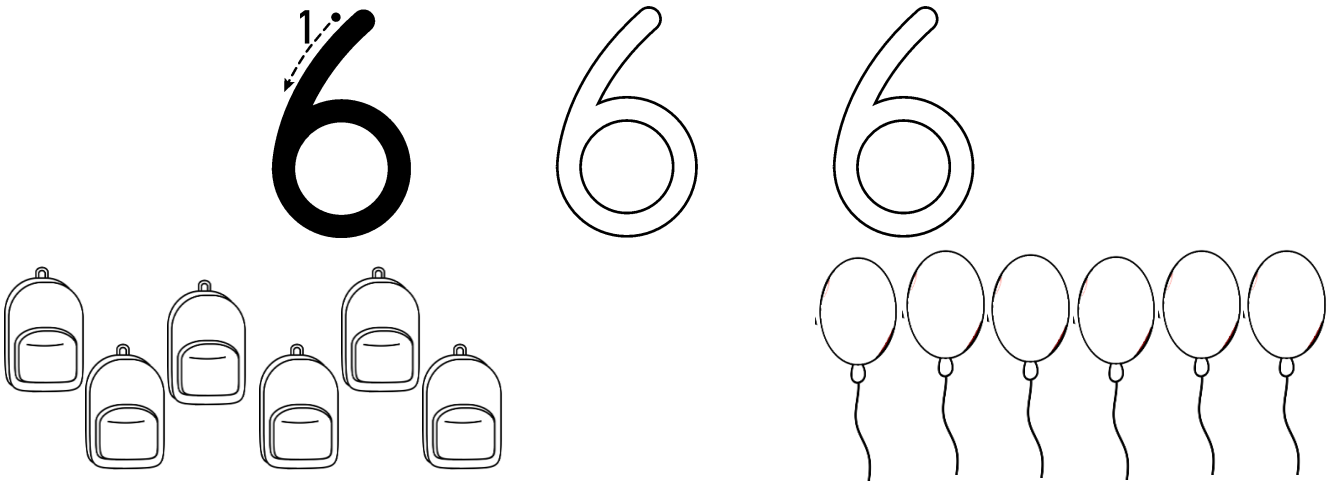

Aşağıdaki şekillerin üzerlerine altlarındaki sayı kadar top çiziniz.

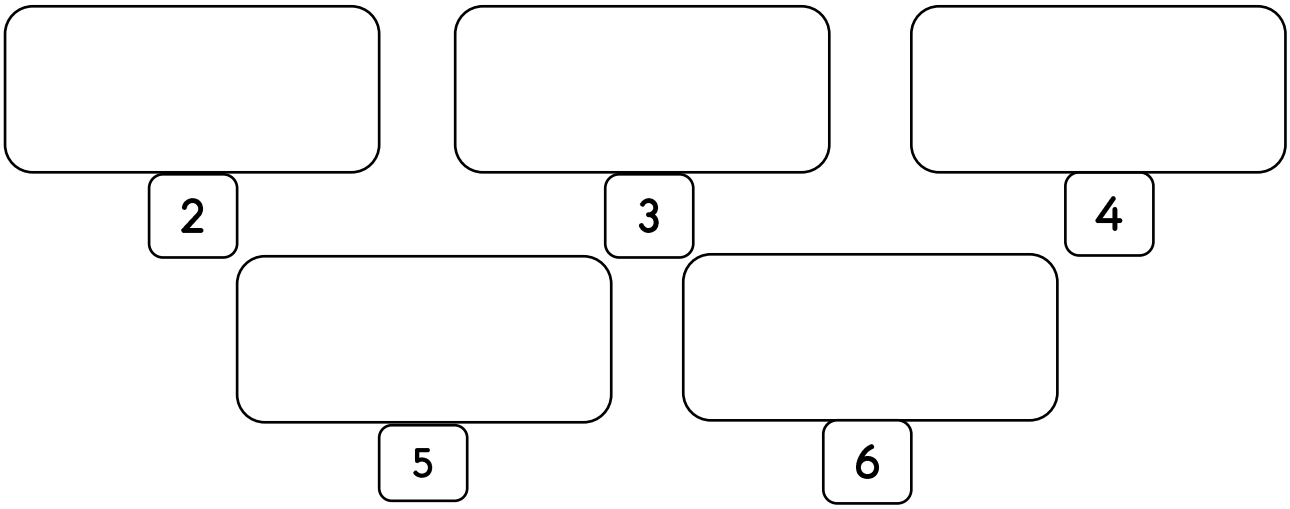