Rakamlar ve Sayılar

Görselleri inceleyerek nesne sayısını yazalım.

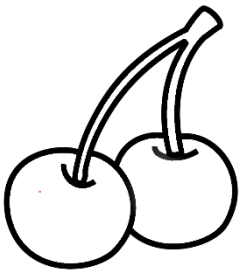

1 2 2 2

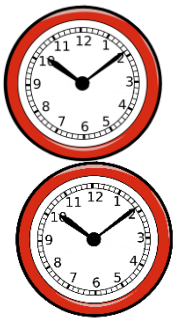

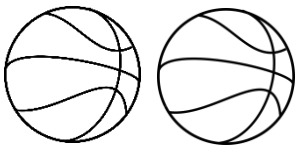

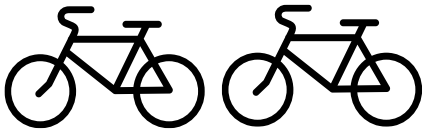

2 2 2 2 2 2 2 2 2 2 2 2 2

2 2 2 2 2 2

2 2 2 2 2

2 2 2 2

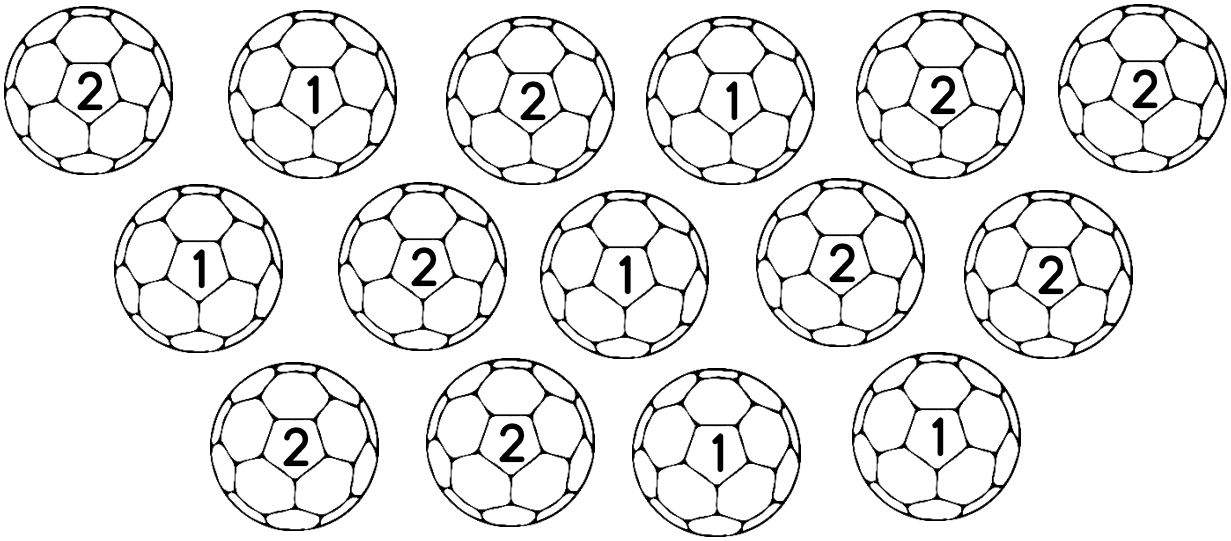

Üzerinde 2 yazan topları boyayınız.