ÇARPMA İŞLEMİ

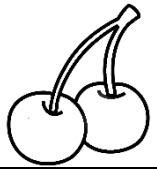

Her satırda kaç tane kiraz olduğunu bulunuz.

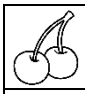	1 x 2 = 2
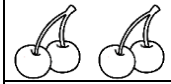	2 x 2 = 4
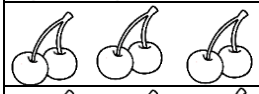	..... x .... = ...
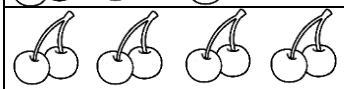	..... x .... = ...
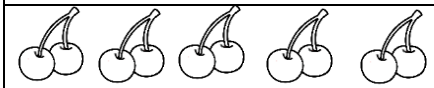	..... x .... = ...
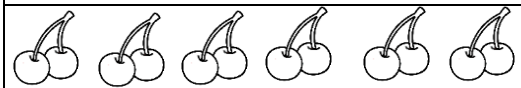	..... x .... = ...
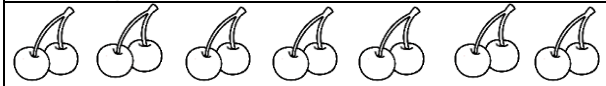	..... x .... = ...
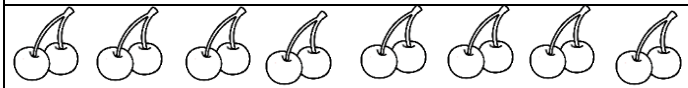	..... x .... = ...
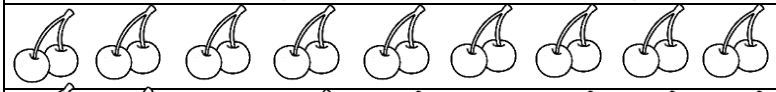	..... x .... = ...
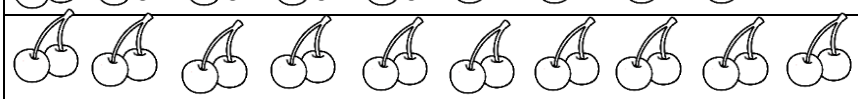	10 x 2 = 20

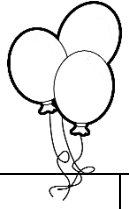

Her satırda kaç tane balon olduğunu bulunuz.

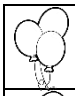	1 x 3 = 3
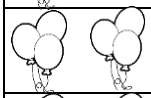	2 x 3 = 6
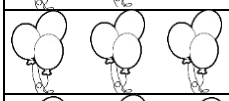	..... x .... = ...
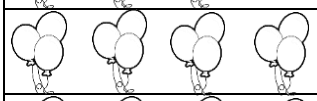	..... x .... = ...
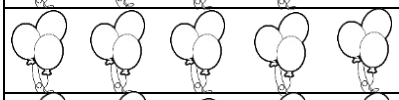	..... x .... = ...
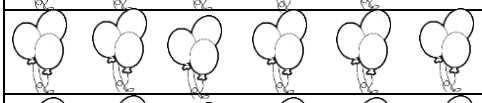	..... x .... = ...
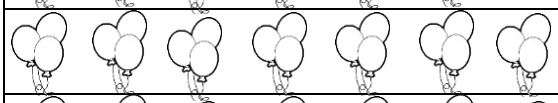	..... x .... = ...
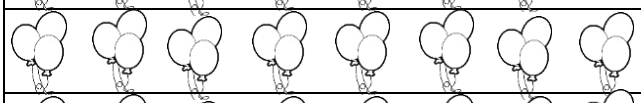	..... x .... = ...
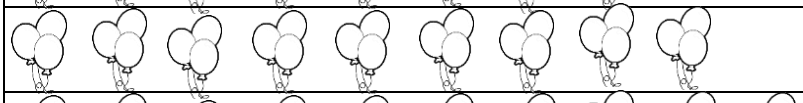	10 x 3 = 30

ÇARPMA İŞLEMİ

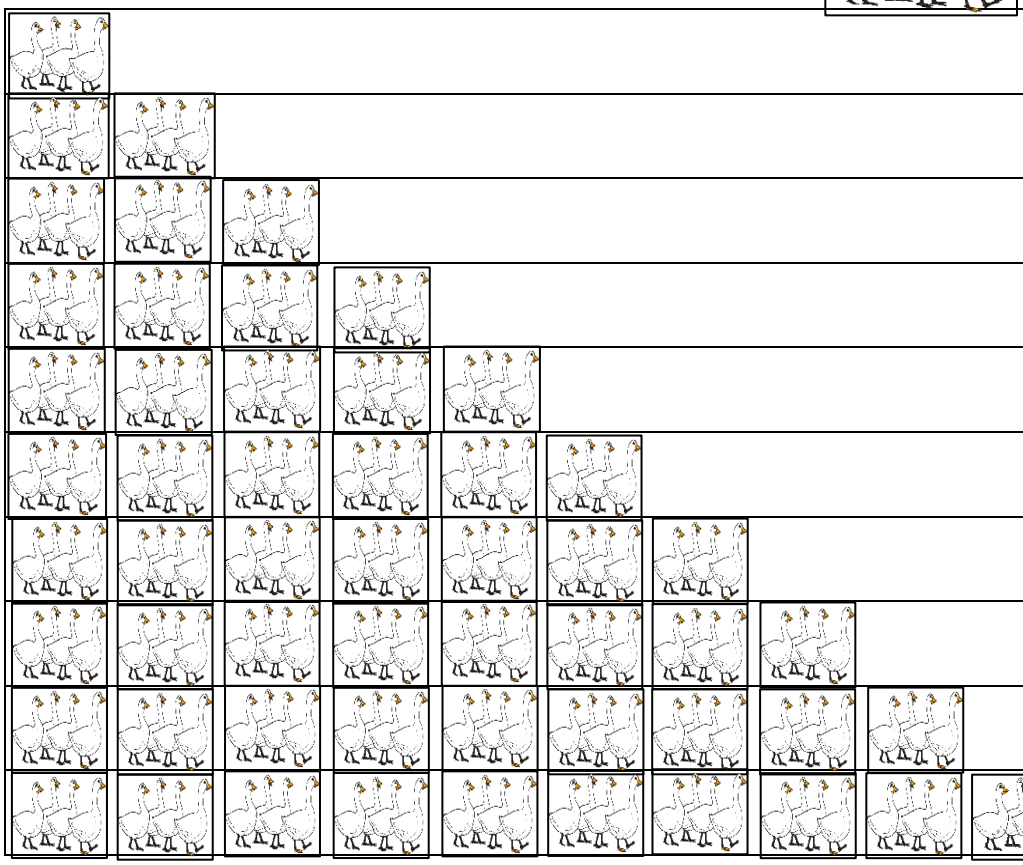

Her satırda kaç tane kaz olduğunu bulunuz.

	1 x 4 = 4
	2 x 4 = 8
	..... x .... = ...
	..... x .... = ...
	..... x .... = ...
	..... x .... = ...
	..... x .... = ...
	..... x .... = ...
	..... x .... = ...
	10 x 4 = 40

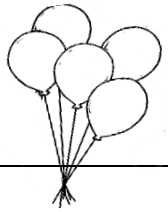

Her satırda kaç tane balon olduğunu bulunuz.

	1 x 5 = 5
	2 x 5 = 10
	..... x .... = ...
	..... x .... = ...
	..... x .... = ...
	..... x .... = ...
	..... x .... = ...
	..... x .... = ...
	..... x .... = ...
	10 x 5 = 50