DOĞAL SAYILARI KARŞILAŞTIRMA, SIRALAMA

Her gruptaki büyük sayıyı belirleyiniz. Büyük sayıların yazılı olduğu meyveleri boyayınız.

a)

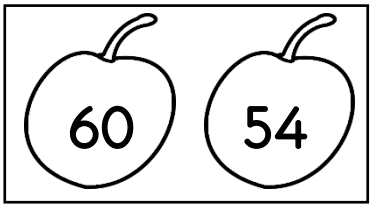

b)

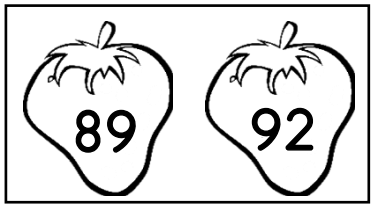

c)

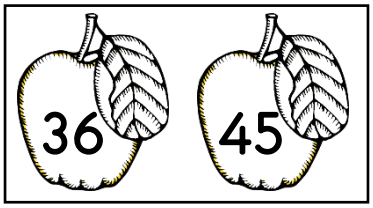

ç)

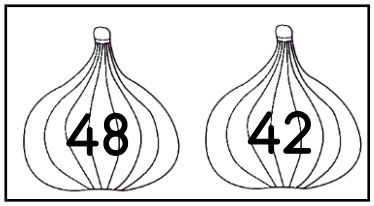

d)

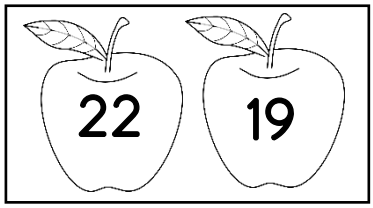

e)

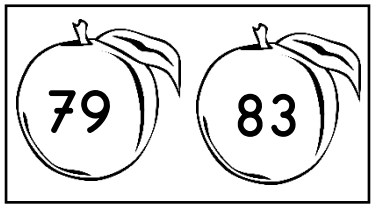

Aşağıda her grupta üzerinde en küçük sayının yazılı olduğu balonu boyayınız

a)

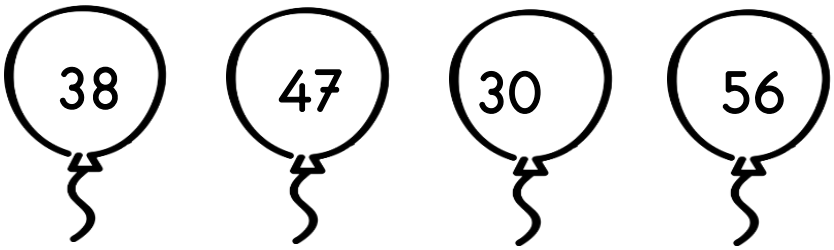

b)

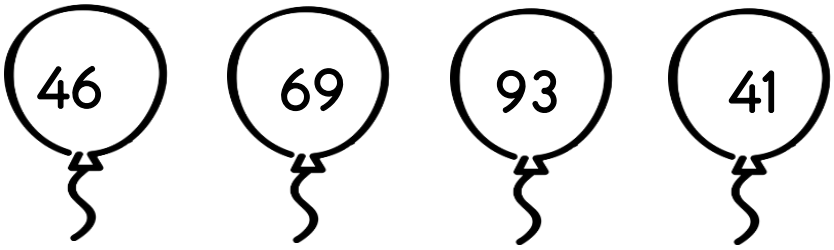

Aşağıda her grupta üzerinde en büyük sayının yazılı olduğu topu boyayınız

a)

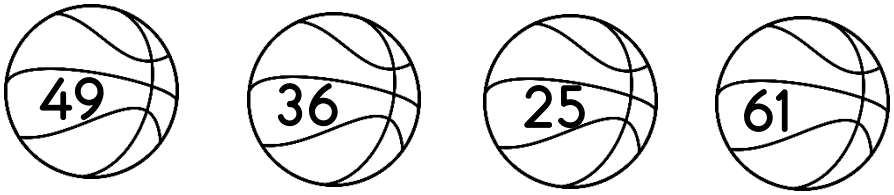

b)

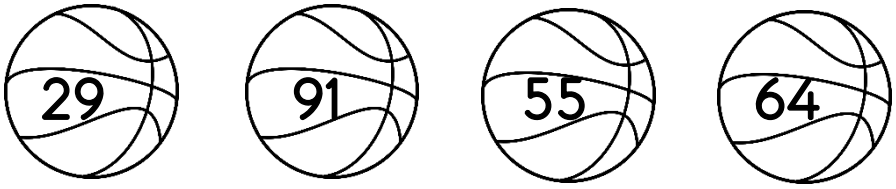

DOĞAL SAYILARI KARŞILAŞTIRMA, SIRALAMA

Verilen sayıları, küçükten büyüğe doğru sıralayıp şekerlerin üzerine yazınız.

28 - 54 - 56 - 73

a) ....

83 - 65 - 32 - 41

b) ....

53 - 16 - 26 - 39

c) ....

Verilen sayıları, büyükten küçüğe doğru sıralayıp arabaların üzerine yazınız.

59 - 62 - 44 - 33

a)

66 - 93 - 49 - 88

b)

19 - 43 - 60 - 27

c)