Aşağıda verilen saatlerin kaçı gösterdiğini örnekteki gibi yazınız.

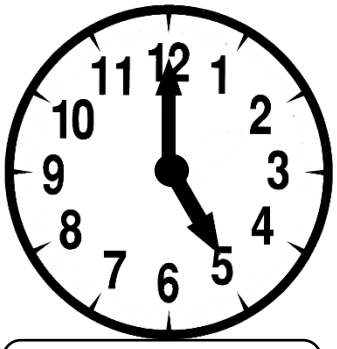

Saat: Beş

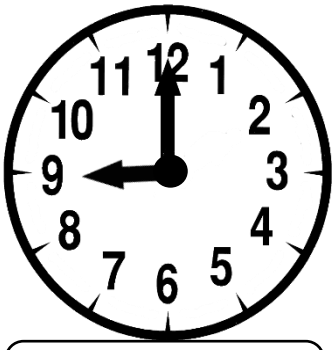

Saat:

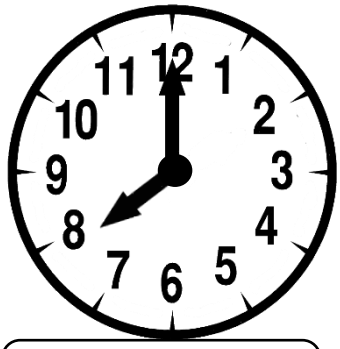

Saat:

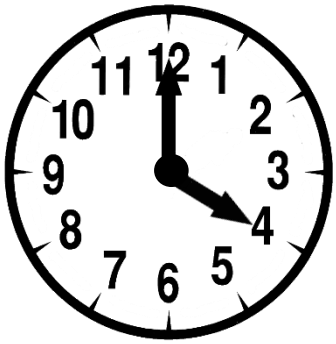

Saat:

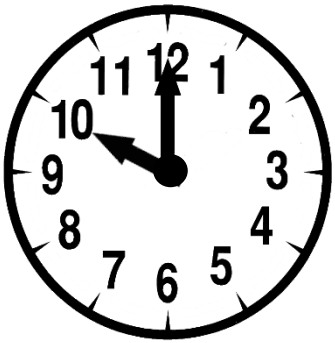

Saat:

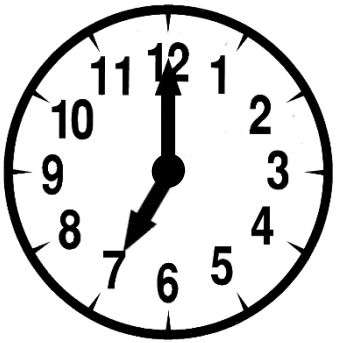

Saat:

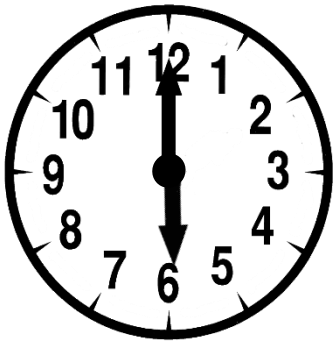

Saat:

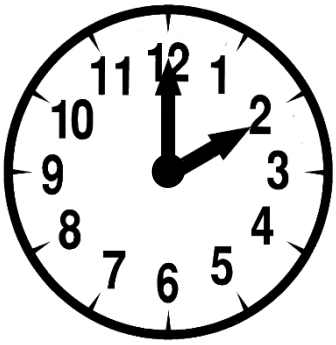

Saat:

Aşağıdaki saatlerin üzerine altındaki saati gösterecek şekilde akrep çiziniz.

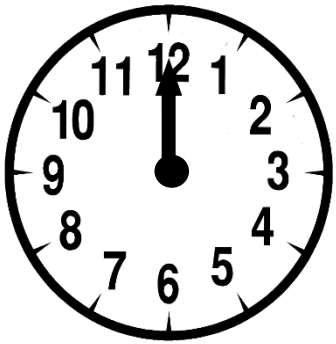

Saat: İki

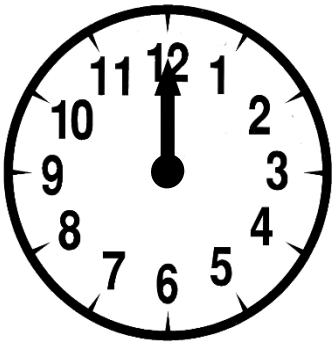

Saat: Altı

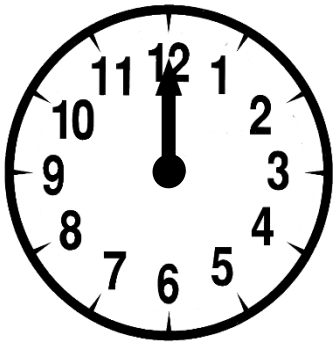

Saat: Dokuz

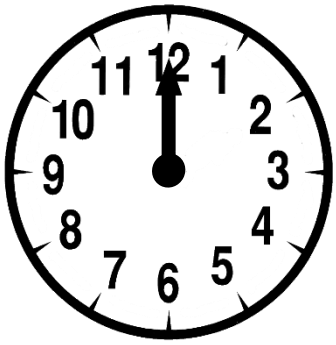

Saat: Yedi

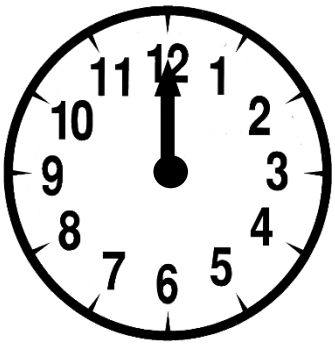

Saat: On

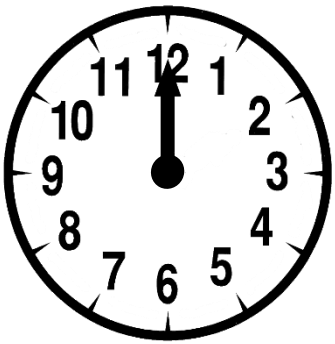

Saat: Beş

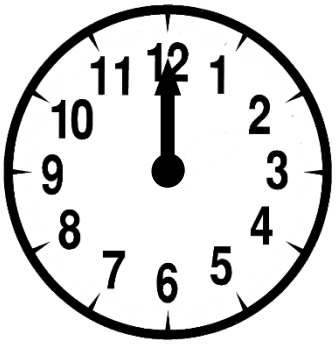

Saat: On bir

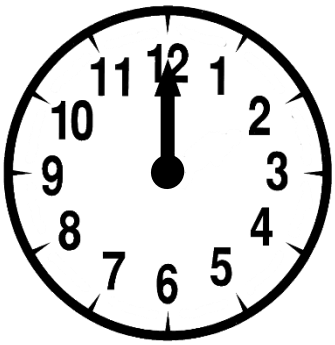

Saat: Üç