ÇIKARMA İŞLEMİ

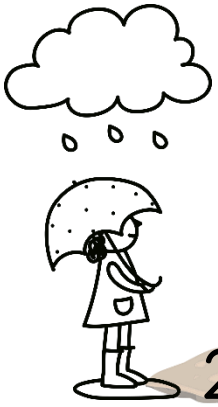

Ceren, evine taşların üzerine basarak gidecek. 20'den geriye doğru birer birer sıralanan taşlara basacak.. Ceren'e yolunu çizerek gösteriniz.

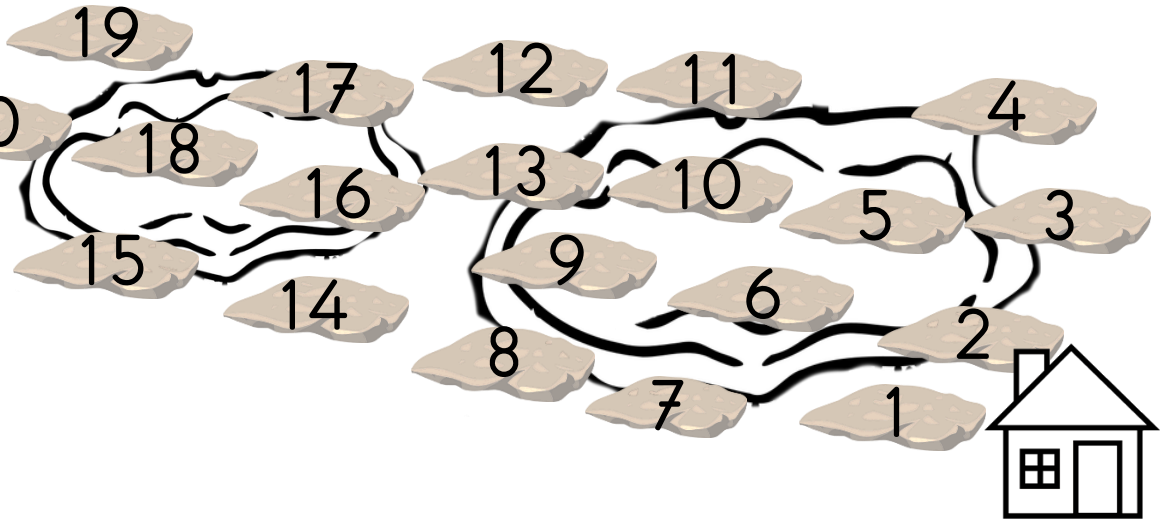

Verilen sayıdan başlayıp geriye doğru birer birer sayarak yazınız.

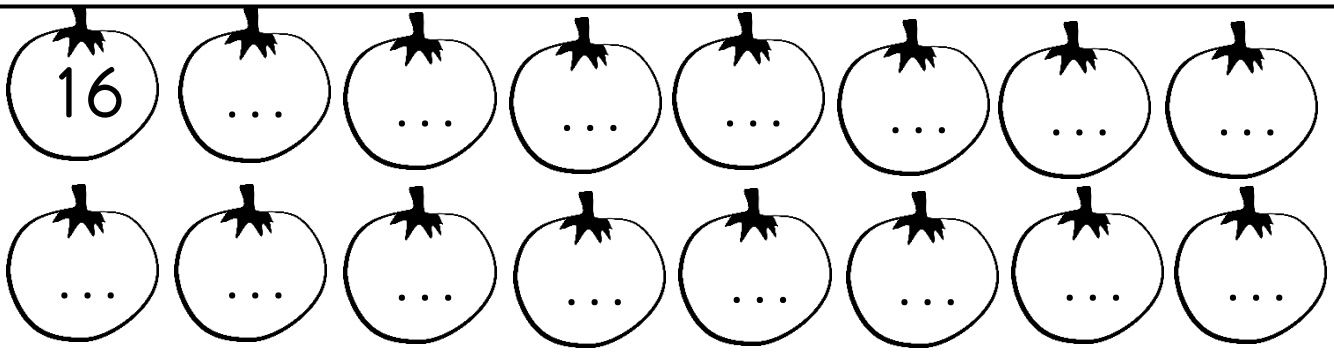

Ağaçtaki elmalardan birkaçı düşüyor. Ağaçta kaç elma kalıyor?

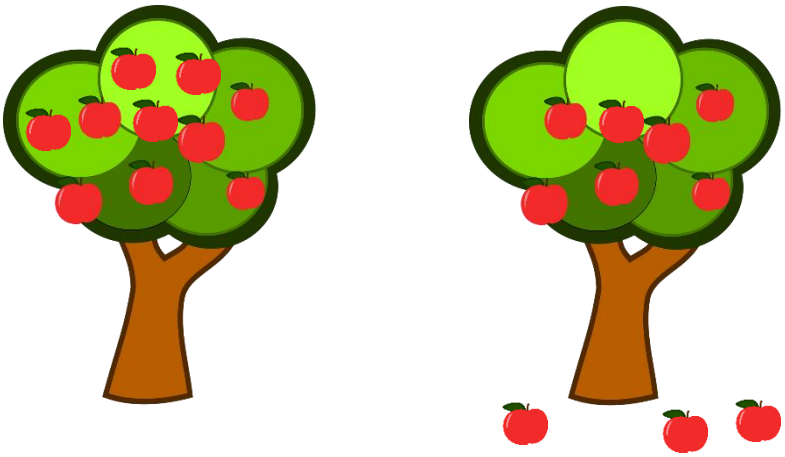

$$\begin{array}{r} 10 \\ -\ 3 \\ \hline 7 \end{array}$$

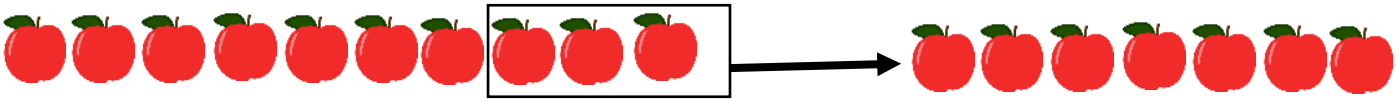

10 - 3 = 7

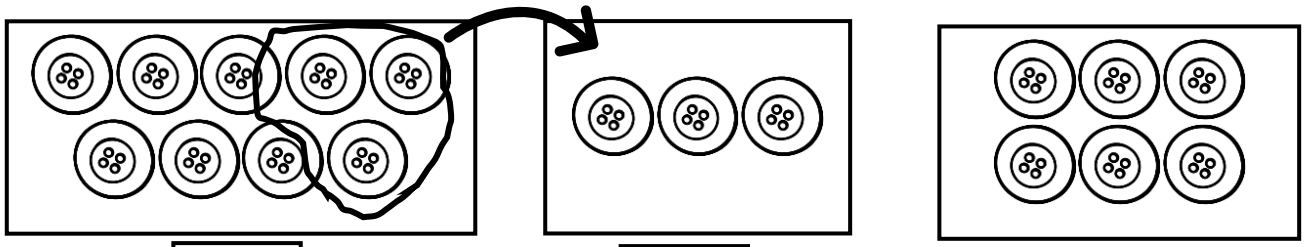

Nesnelerden belirtilen kadarını örnekteki gibi ayırarak işlemleri tamamlayınız.

9 – 3 = 4

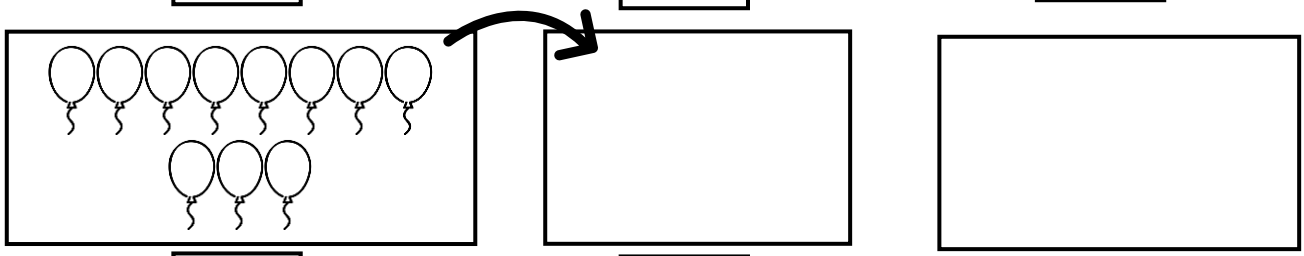

11 – 5 = ☐

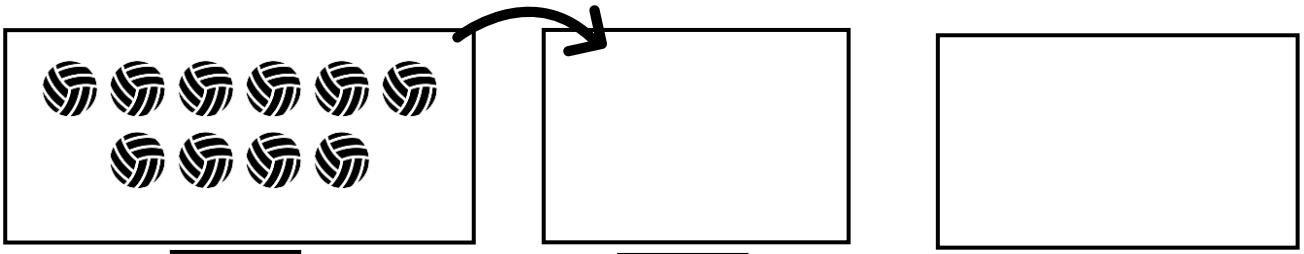

10 – 4 = ☐

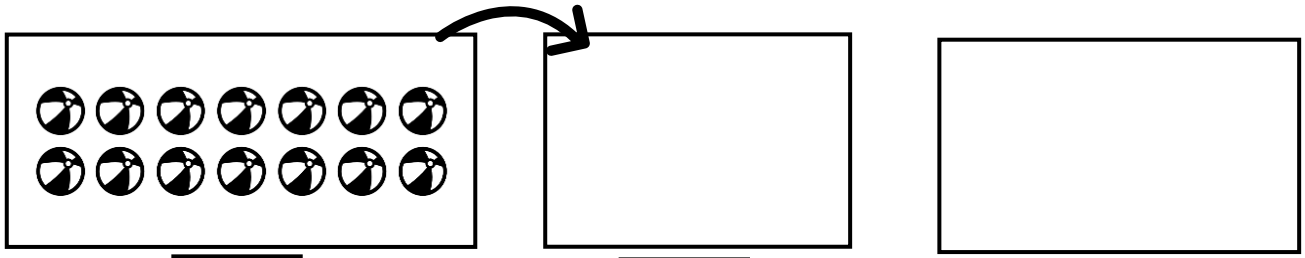

14 – 6 = ☐

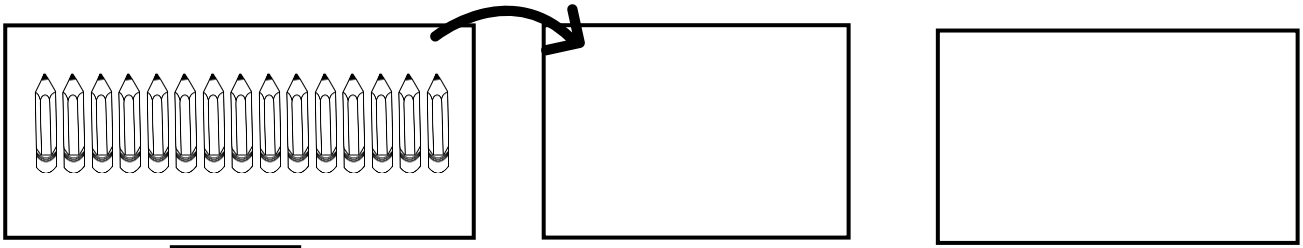

15 – 5 = ☐